ST. THOMAS SCHOOL SAHIBABAD
CYCLE – III PRACTICE SHEET (2025-26)
MATHEMATICS
UKG

NAME: -_____ DATE: - _____

Q1.

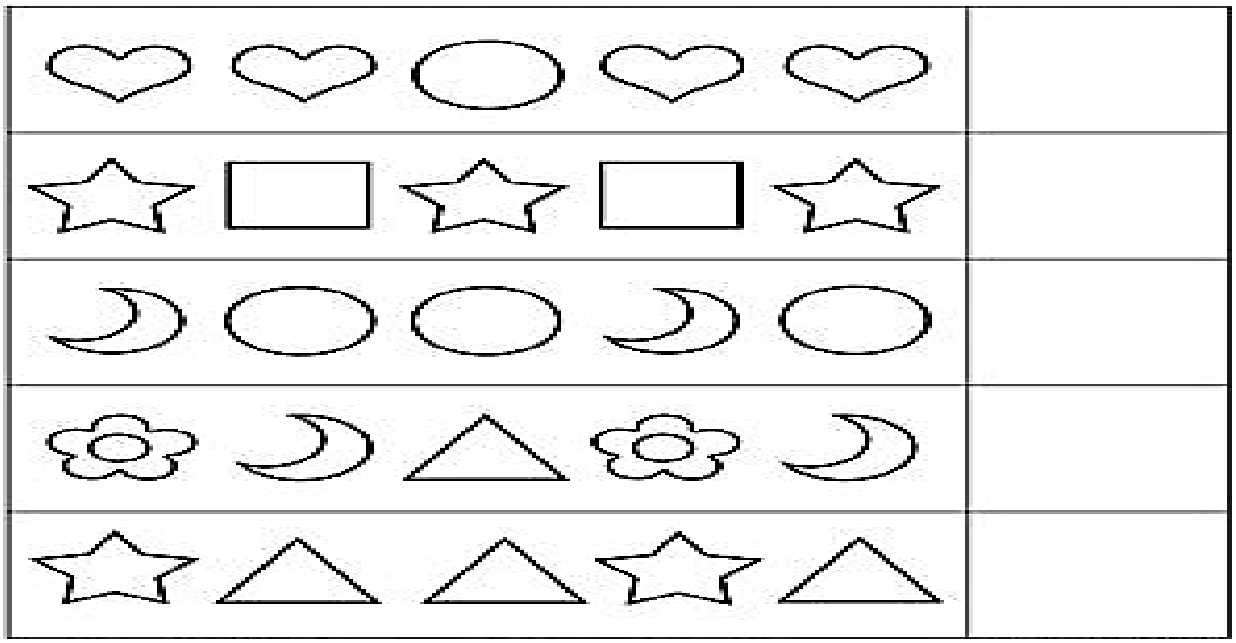

Complete the pattern what comes next.

Q2. Write Forward counting 51 to 70.

T	0
5	1

T	O
6	1

Q3.

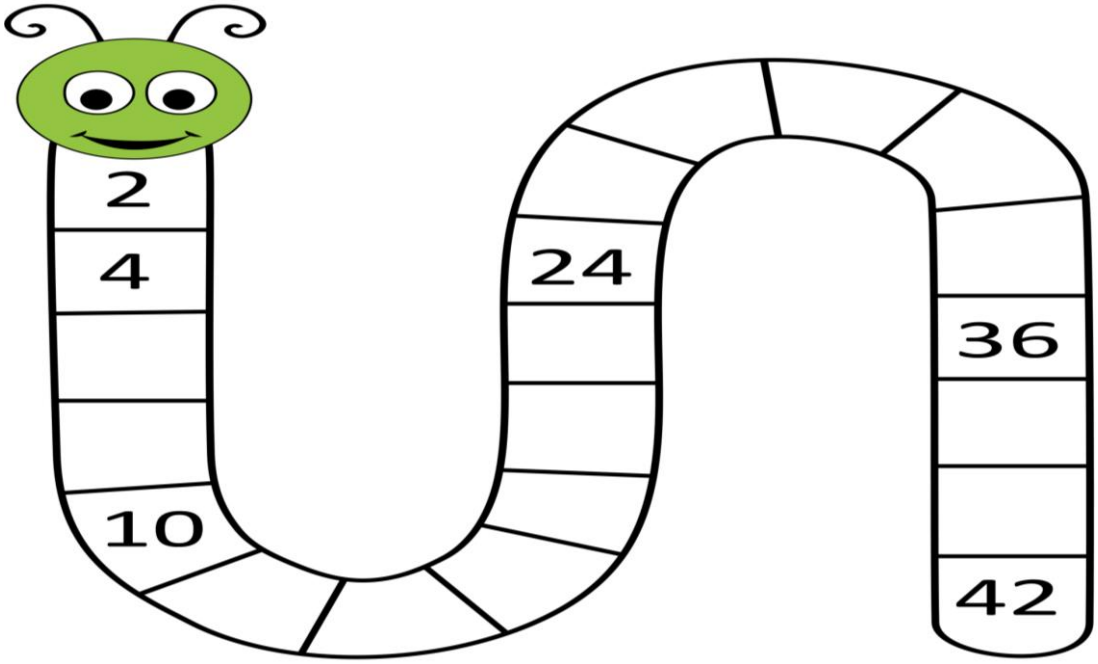

Complete the series by skip counting.

Q4.

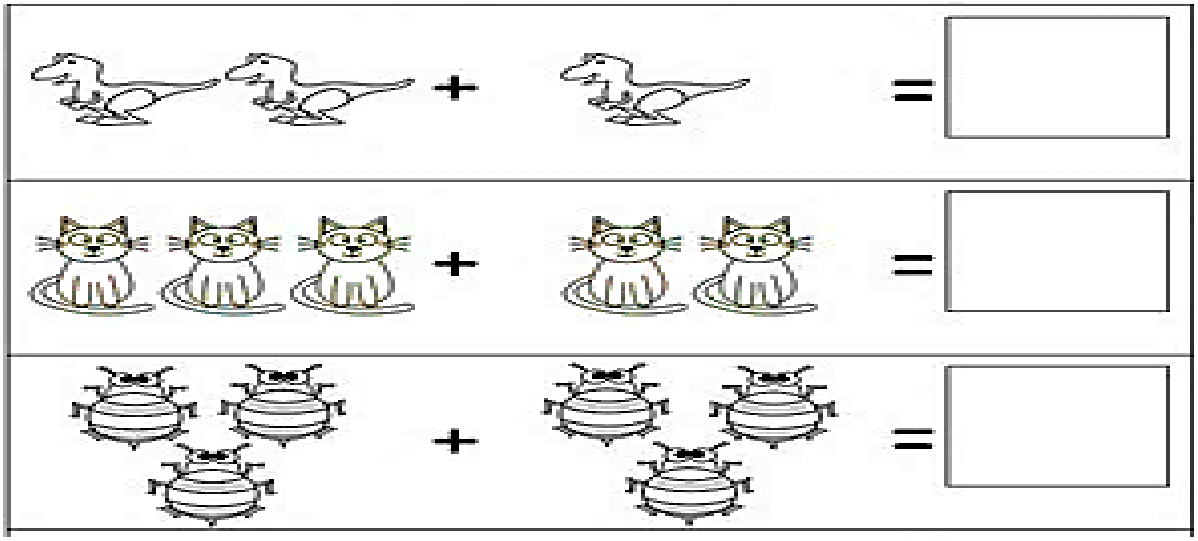

Count and write the sum.

Q5. Add.

3	**6**	**5**
+ 4	**+ 2**	**+ 3**

Q6. Fill in the missing numbers by skip counting.

5		**15**		**25**	**35**		**45**		**55**