ST. THOMAS SCHOOL SAHIBABAD

CYCLE – IV PRACTICE SHEET (2025-2026)

EVS

LKG

NAME : _____ **DATE :_____**

Q1.

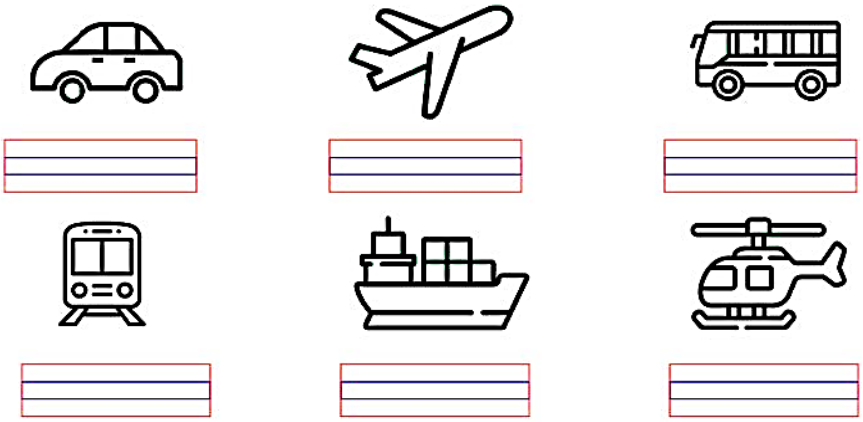

Write 'A' for air transport, 'W' for water transport and 'L' for land transport in the boxes given below:

Q2.

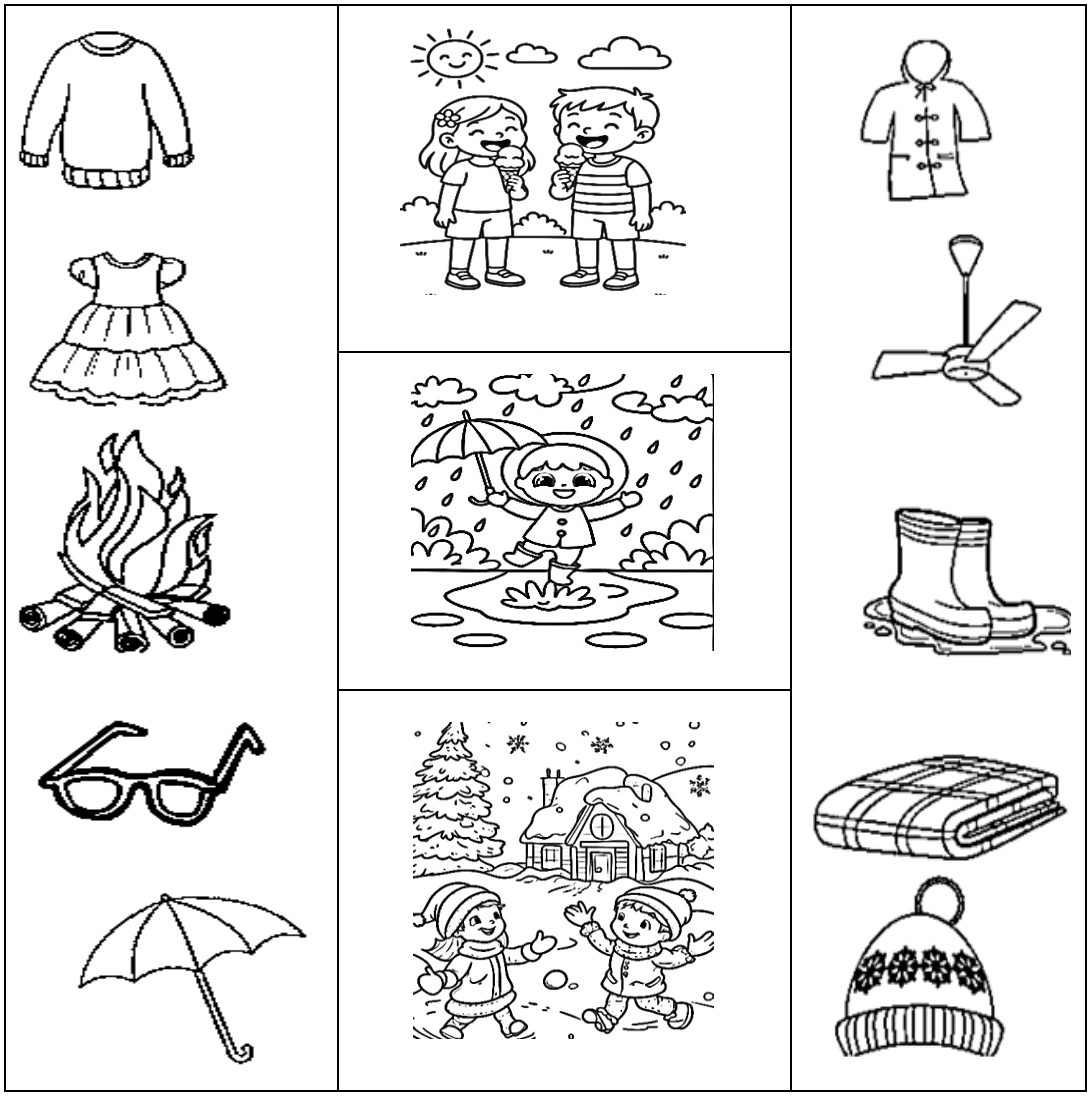

Match the things to the correct season:

Q3.

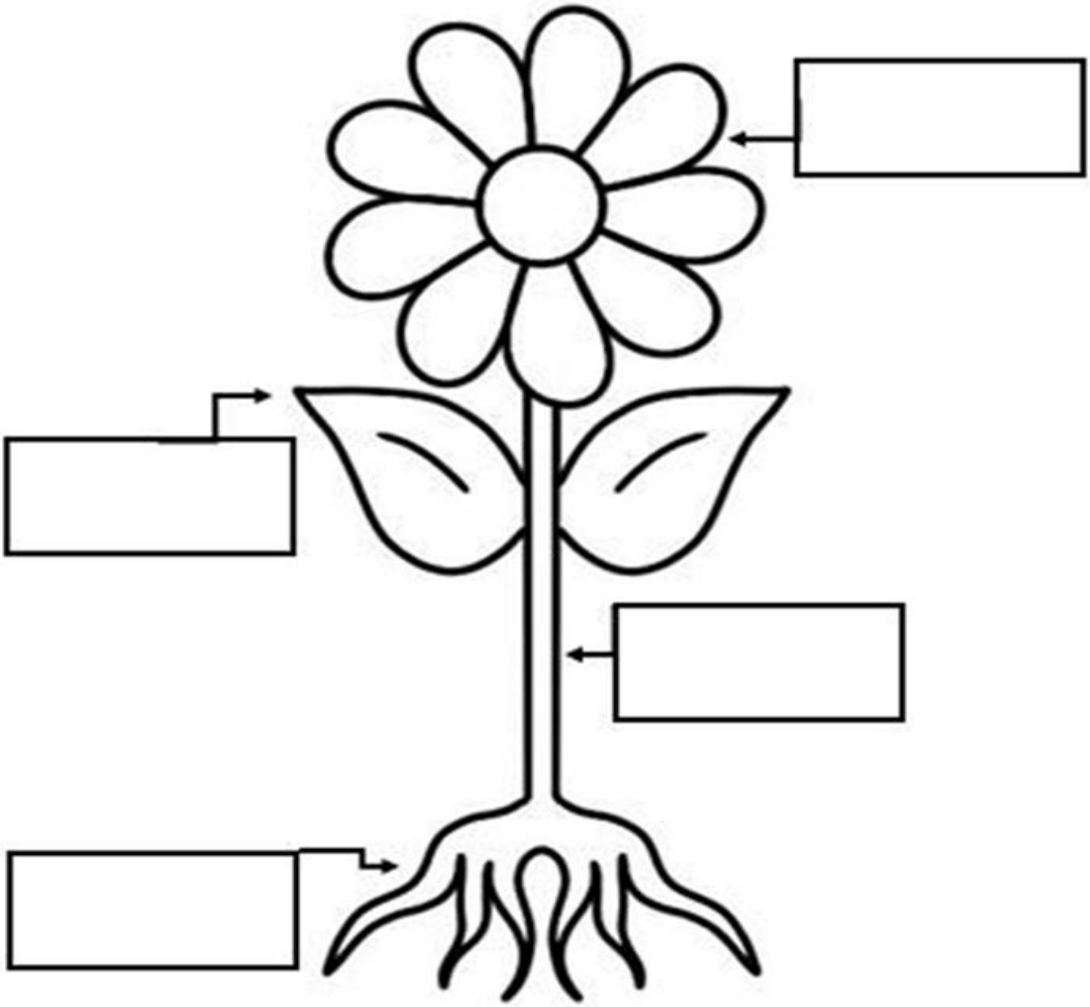

Label the parts of the plant and colour it:

Q4. Draw and colour any two objects seen during the day and two objects seen at night:

Day	Night

Q5.

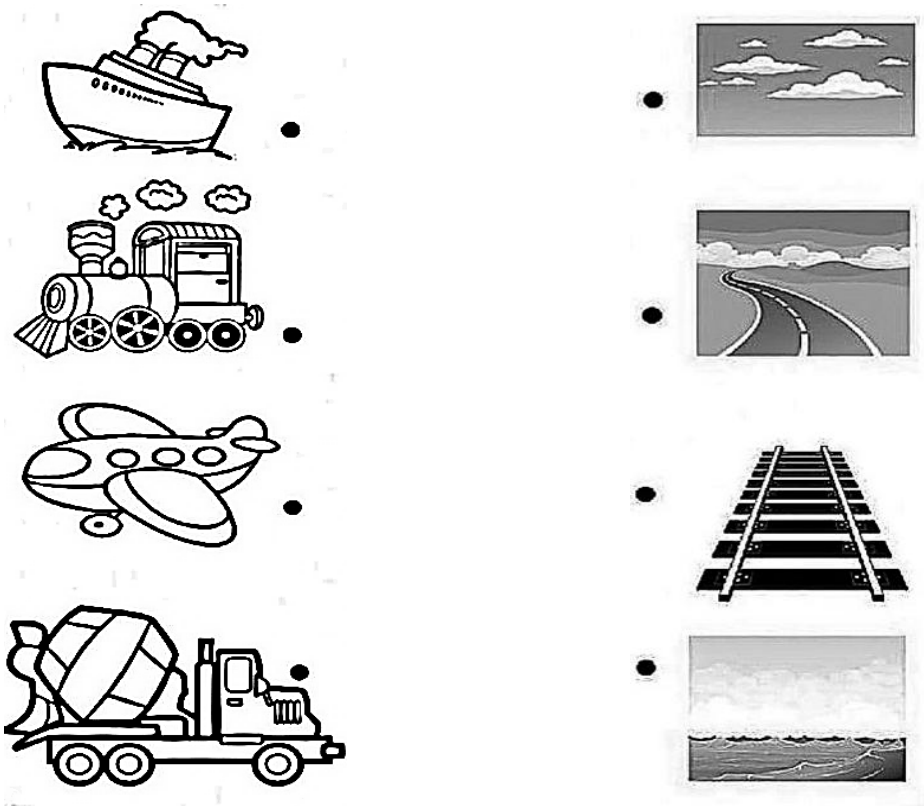

Match the vehicles with the places where they move:

Q6.

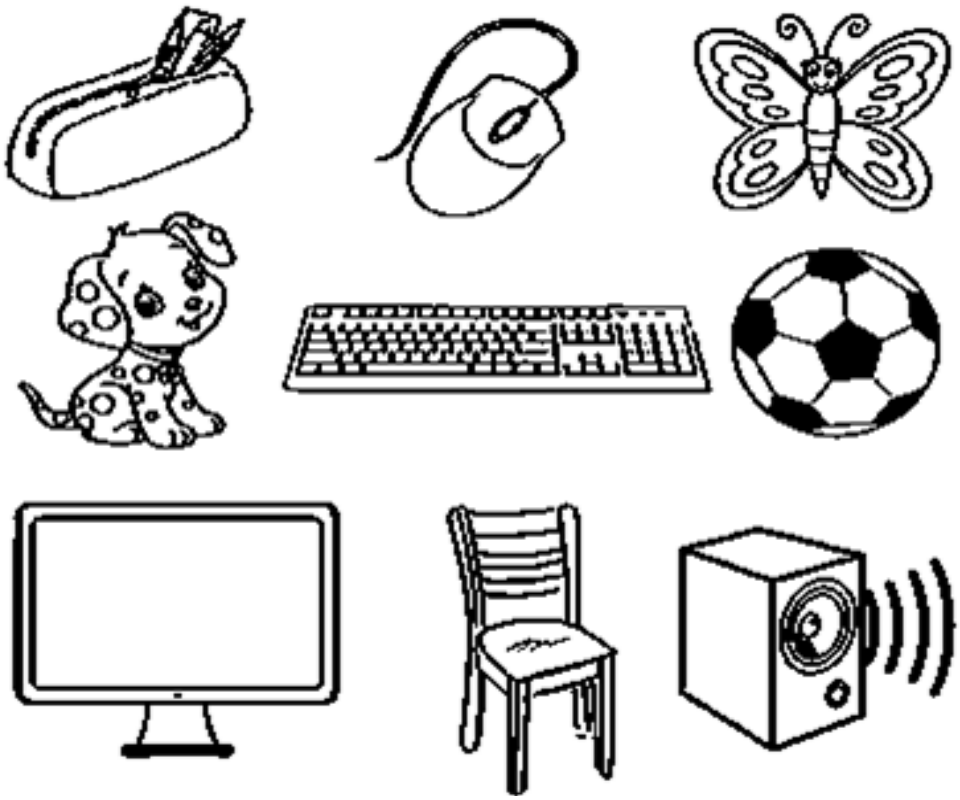

Colour all the computer parts that you find below: